Creating groups of 10

Grade 1 Base Ten Blocks Worksheet

Draw loops around sets of 10 blocks. Redraw the blocks as sets of ten. Write the number.

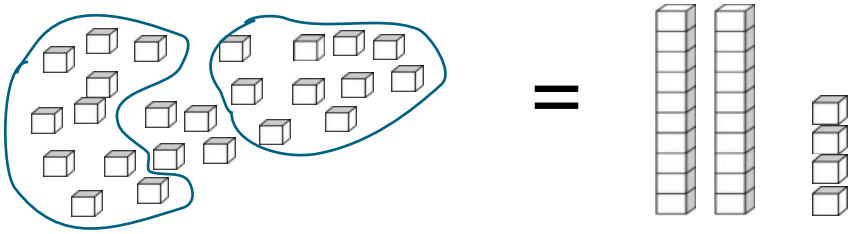

= = 24

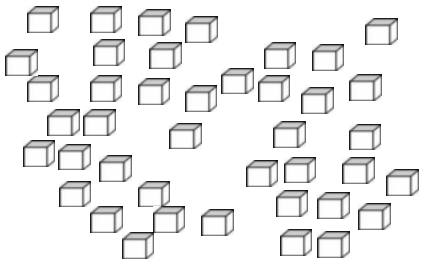

= =

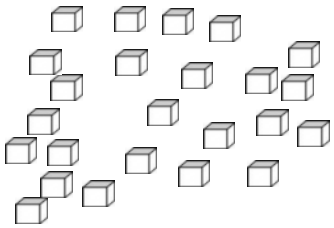

= =

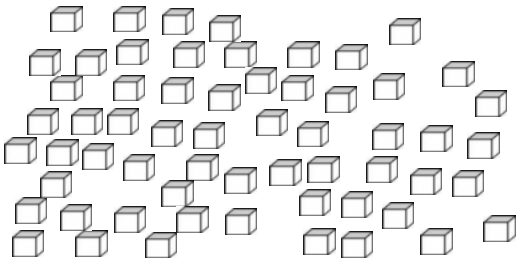

= =

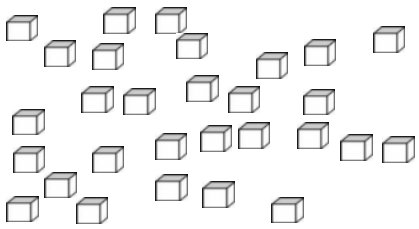

= =